Craigie High School

National 5 Biology

Unit 2

Multicellular Organisms

Ink Exercise Four

Reproduction, Variation and Inheritance.

Name: _____

Class: _____

Question 1

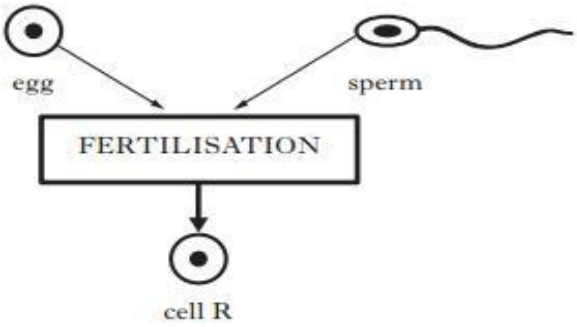

. The diagram below shows the process of fertilisation.

Cell R is

A a zygote

B a gamete

C an ovule

D an embryo.

Question 2

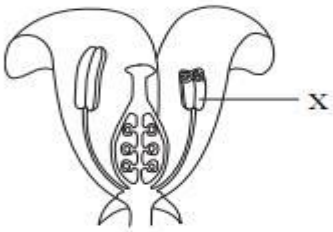

The diagram below shows the main parts of a flower.

Which line in the table identifies X and the type of gamete it produces?

	Name of X	*Type of gamete produced*
A	ovary	male
B	ovary	female
C	anther	female
D	anther	male

Question 3

Sperm production in humans is controlled by two hormones, P and Q.

As levels of P rise, sperm production increases.

As levels of Q rise, sperm production decreases.

Which of the graphs below shows the changes in hormone levels of a man whose sperm production is decreasing?

A

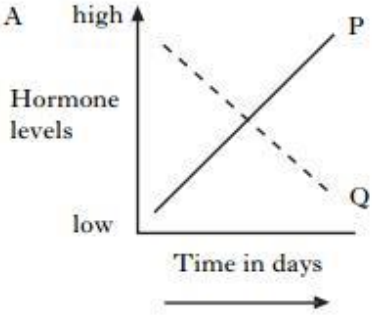

B

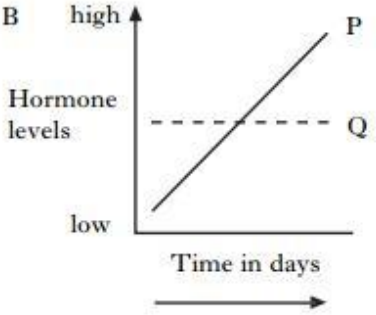

C

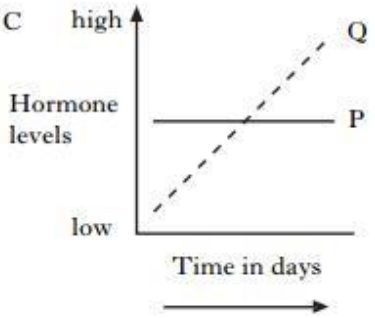

D

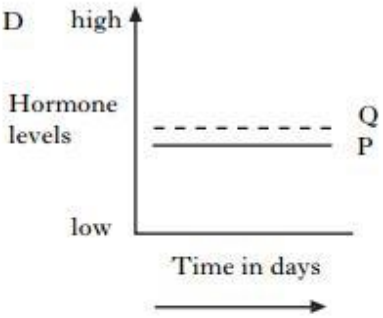

Question 4

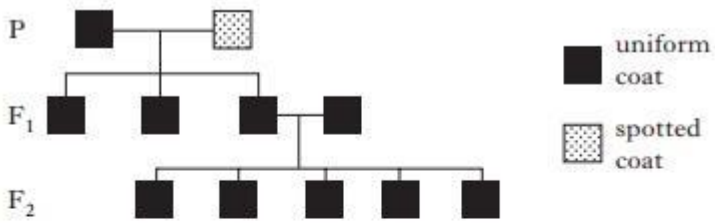

From the family tree above, in which generation(s) are all the dogs heterozygous for coat colour?

A P only

B F_1 only

C F_2 only

D P and F_1

Question 5

A hairy stemmed pea plant is crossed with a smooth stemmed pea plant. All the F_1 plants had hairy stems.

The genotype of the F_1 plants was

A heterozygous

B homozygous

C dominant

D recessive.

Question 6

Distichiasis is a dominant characteristic in humans which causes the person to have two rows of eyelashes.

A woman who is homozygous for the condition and a man who is unaffected have children.

What proportion of their children would be expected to have *Distichiasis*?

A 0%

B 25%

C 50%

D 100%

Question 7

A hairy stemmed pea plant was crossed with a smooth stemmed pea plant and all of the F_1 had hairy stems.

The genotype of the hairy stemmed parent plant is

A heterozygous dominant

B heterozygous recessive

C homozygous recessive

D homozygous dominant.

Question 8

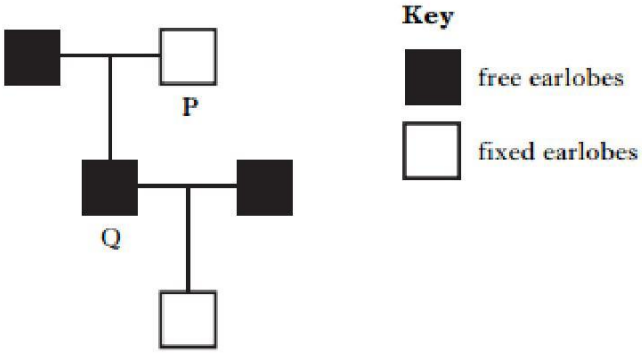

In humans, the allele for free earlobes (E) is dominant to the allele for fixed earlobes (e).

The diagram below shows the inheritance of this characteristic.

Which line in the table identifies correctly the genotypes of persons P and Q?

	Genotype	
	P	*Q*
A	ee	EE
B	ee	Ee
C	EE	Ee
D	Ee	Ee

Question 9

In gerbils, agouti coat colour is dominant to white.

Some heterozygous gerbils were allowed to interbreed and 56 offspring were produced. What would be the expected number of agouti gerbils?

A 14

B 28

C 42

D 56

Question 10

In the fruit fly *Drosophila*, the allele for normal wings is dominant to the allele for short wings.

A normal winged fly was crossed with a short winged fly and all the F_1 offspring had normal wings.

If these F_1 offspring were to mate with each other, what percentage of the F_2 offspring would be expected to have normal wings?

A 25%

B 50%

C 75%

D 100%

Question 11

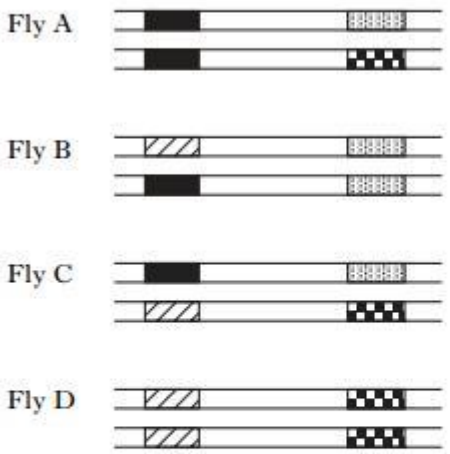

The diagram below shows the same sections of matching chromosomes found in four fruit flies, A, B, C and D.

The genes shown on the chromosomes can be identified using the following key.

Key

- gene for striped body
- gene for unstriped body
- gene for normal antennae
- gene for abnormal antennae

Which fly is homozygous for both genes?

Question 12

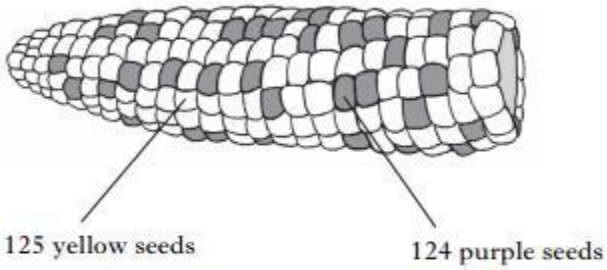

In corn on the cob, yellow seed (G) is dominant to purple seed (g). The cob shown below shows some yellow and some purple seeds. The seeds have been counted.

The genotypes of the parents that produced this cob were

A GG × gg

B Gg × gg

C gg × gg

D Gg × Gg.

Question 13

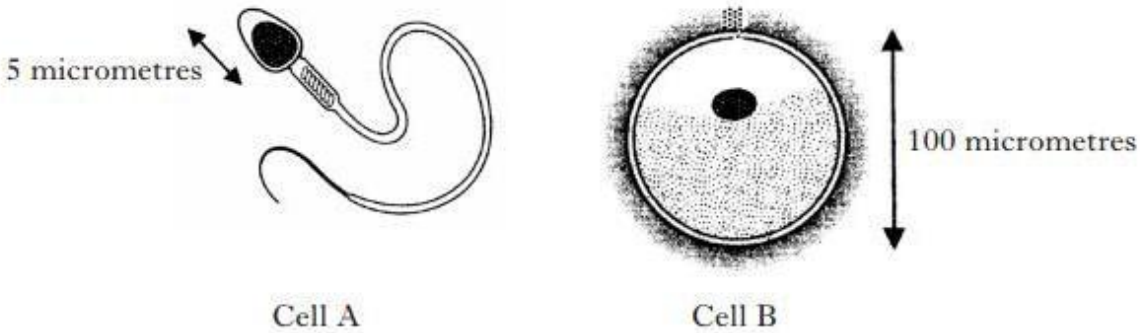

(i) Name cells A and B.

Cell A _____ Cell B _____

(ii) Give **one** feature of cell A which makes it different from cell B.

_____

(iii) Name the organ which produces cell A.

_____

Question 14

The following table shows four blood groups and their frequency in a population.

Blood Group	*Frequency in population* (%)
O	44
A	42
B	10
AB	4

(*a*) Calculate the simplest whole number ratio of the frequency of blood groups O to AB.

Space for calculation

Blood group _____ : _____
O AB

(*b*) Name the type of variation shown by these blood groups.

_____

Question 15

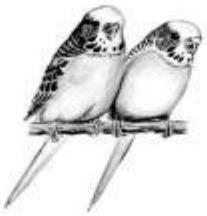

The difference between blue and green feather colour in budgerigars (budgies) is determined by a single gene. The allele for green (G) is dominant and the allele for blue (g) is recessive.

True-breeding blue males were allowed to breed with true-breeding green females. The offspring were allowed to interbreed to produce a second generation.

(*a*) Explain what is meant by the term "true-breeding", in terms of the alleles present.

_____

(*b*) Give the genotype(s) and phenotype(s) of the F_1 generation.

genotype(s) _____

phenotype(s) _____

Question 16

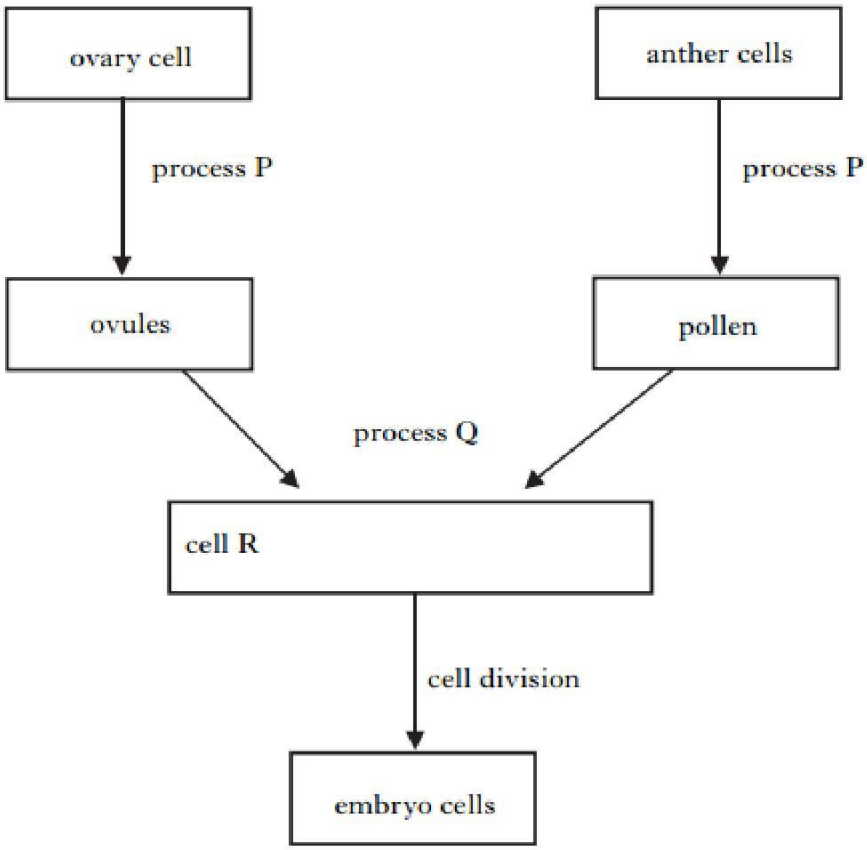

(*a*) The diagram below shows a summary of events that occur during reproduction in a flowering plant.

(i) **Complete the diagram** by entering the name of cell type R.

(ii) Which process in the diagram represents fertilisation?

_____

(iii) Complete the following table by inserting a tick (✓) in the correct boxes to show which of the cells in the diagram have a double or single set of chromosomes.

Cell	*Double set of chromosomes*	*Single set of chromosomes*
anther		
ovule		
R		
embryo		

Question 16

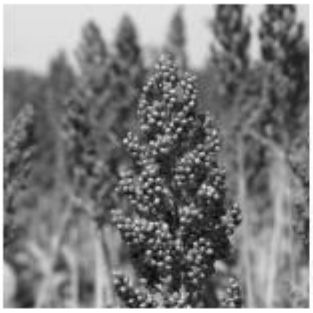

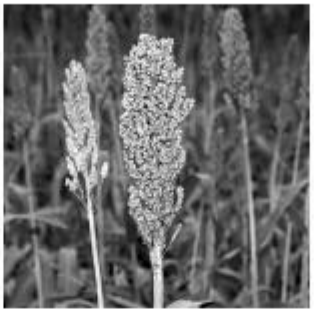

Sorghum is an important food crop in some parts of the world.

The colour of the seed husk (coat) is controlled by a single gene.

Purple husk colour (H) is dominant to tan husk colour (h).

(*a*) A true breeding purple husk plant is crossed with a true breeding tan husk

(i) What other term is used in genetics to indicate true breeding?

(ii) Complete the genotypes of the parental (P) generation below:

P	purple	X	tan
P genotypes	_____		_____

(iii) State the phenotype(s) of the F_1 plants.

F_1 phenotype(s) _____

(*b*) An individual from the F_1 generation is crossed with a true breeding tan husk plant.

(i) Complete the Punnett square to show the expected results of this cross.

		Genotypes of gametes from F_1 plant	
Genotype of gametes from tan husk plant			

(ii) State the expected phenotype ratio for the offspring of this cross.

_____ : _____

purple tan

Question 17

Hair appearance in mice is controlled by a single gene.

Wavy hair (H) is dominant to straight hair (h).

Two homozygous mice were crossed, one had wavy hair and one had straight hair.

(i) Complete the genotypes of the parental generation (P).

	Wavy haired	×	**Straight haired**
P genotypes	_____	×	_____

(ii) State the phenotype of the F_1 mice.

F_1 phenotype _____

(iii) An F_1 mouse was crossed with a straight haired mouse.

State the genotype of the wavy haired offspring.

Space for working

Genotype _____

Question 18

Candytuft is a plant with white or pink flowers. The two forms of the gene responsible for the flower colour are:

P = pink flowers and **p** = white flowers.

(*a*) A plant breeder crossed two pink flowered plants as shown below.

Parents **Pp** × **Pp**

(i) What is the expected ratio of pink to white flowered plants in the offspring?

_____ : _____
pink : white

(ii) If 48 offspring had been produced, how many white flowered plants would have been expected?

Space for calculation

_____ white flowered plants

(iii) The offspring actually consisted of 24 pink flowered and 16 white flowered plants.

What is the simplest whole number ratio of pink to white flowered plants in the offspring?

Space for calculation

_____ : _____
pink : white

(iv) Suggest a reason for the difference between the expected ratio and the observed ratio.

_____

Question 19

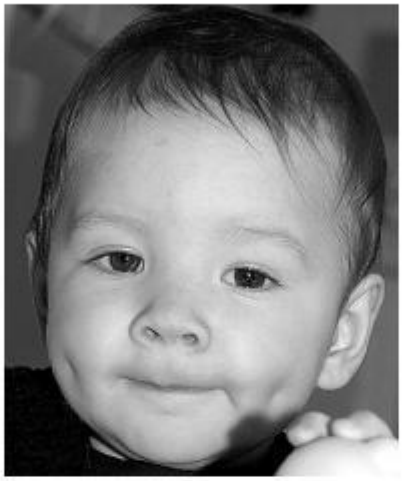

(*a*) The photograph shows a child with dimples. Dimples are small indentations in the cheeks. Their presence is controlled by a single gene which has two forms. The dominant form (**D**) gives dimples. The recessive form (**d**) gives no dimples.

(i) What name is given to different forms of the same gene?

_____

(ii) The parents of the child are known to have the following genotypes.

DD × dd

Underline **one** option in each bracket to make the following sentence correct.

The parents have {the same / different} phenotypes and {the same / different} genotypes.

(iii) What is the genotype of this child?

_____

Question 20

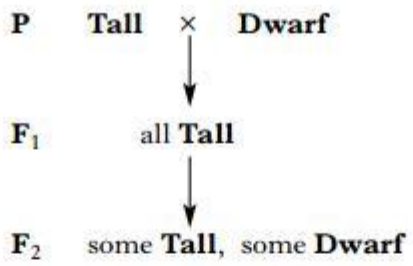

The diagram shows a cross between tall and dwarf pea plants.

(i) What would be the predicted ratio of **Tall** to **Dwarf** plants in the $\mathbf{F_2}$ generation?

_____ : _____
Tall **Dwarf**

(ii) The observed ratio of **Tall : Dwarf** plants was different from the expected ratio.

Give an explanation for this difference.

_____

(iii) Identify the true-breeding plants from the above cross.

Tick (✔) the box(es) of the correct plant(s).

Tall P ☐

Dwarf P ☐

Tall $\mathbf{F_1}$ ☐

Question 21

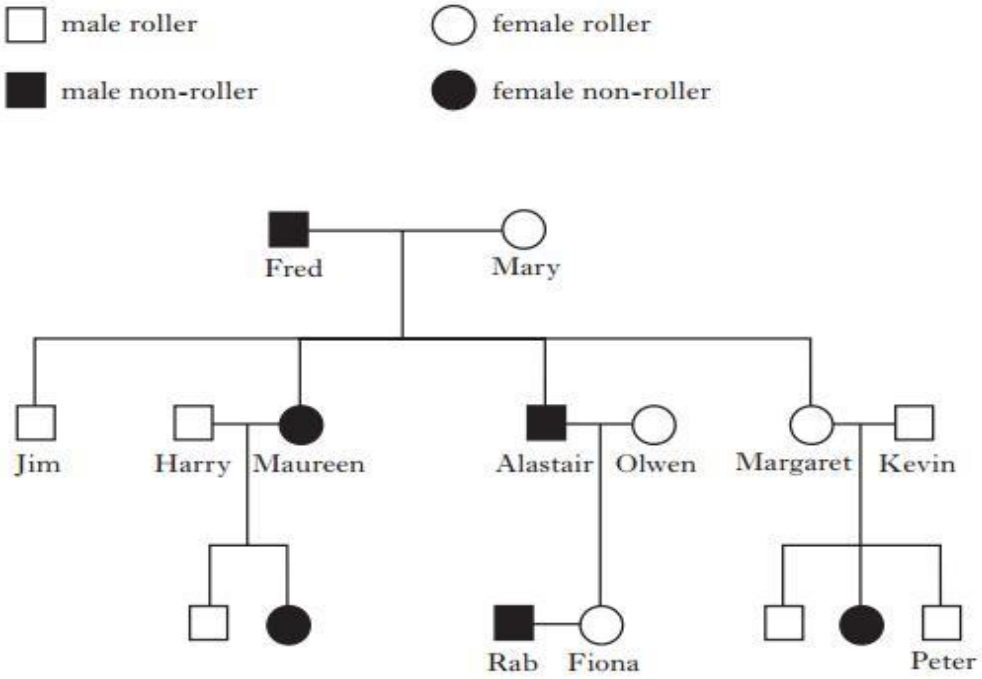

Tongue-rolling is an inherited characteristic. The diagram below shows the pattern of its inheritance in one family.

(i) Using **R** for the dominant form of the gene and **r** for the recessive form, state the genotypes of:

1 Maureen _____

2 Jim _____

3 Kevin _____

(ii) If Rab and Fiona have a child, what are the chances of the child being able to roll its tongue?

Space for working

_____

(iii) Which of the original parents could be described as true-breeding?

Tick (✓) the correct box.

Fred ☐ Mary ☐

Both ☐ Neither ☐

(iv) Name a tongue-roller from the F_1 generation.

_____

(*b*) Explain why the proportions of the offspring phenotypes from genetic crosses are not always exactly as predicted.

_____

_____

(*c*) What term is used for the different forms of the same gene?

_____

Question 22

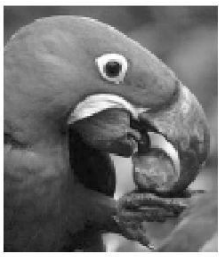

Feather colour in parrots is controlled by a single gene. Blue feather colour (B) is dominant to yellow feather colour (b).

(*a*) A homozygous blue parrot is crossed with a homozygous yellow parrot.

(i) Complete the genotypes of the P generation.

P phenotype blue X yellow

P genotype _____ _____

(ii) State the genotype of the F_1 parrots.

F_1 genotype _____

(iii) State the phenotype of the F_1 parrots.

F_1 phenotype _____

(*b*) An F_1 individual is crossed with a true breeding yellow parrot.

Complete the punnet square to show the expected results of this cross.

		Genotype of gametes from F_1 parent	
Genotype of gametes from yellow parent			